1. Number Symbols with Circles

Name _____

FRACTION	Number of selected (red) parts	Number of parts in whole circle	Write the number symbol for this fraction	Write the word name for this fraction
1. 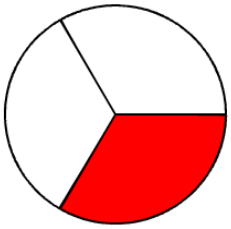				
2. 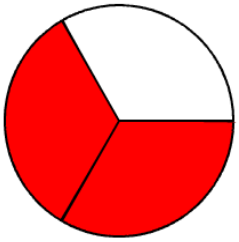				
3. 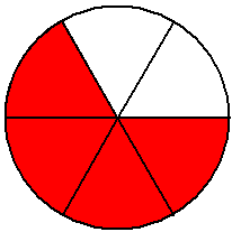				
4. 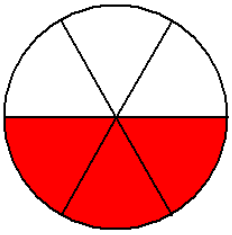				
5. 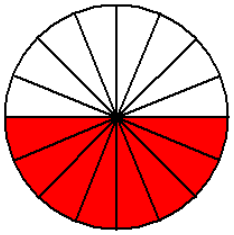				
6. 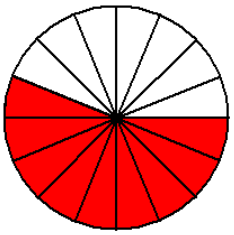				

2. Number Symbols with Lines

Name _____

FRACTION	Number of selected (red) parts	Number of parts in whole line	Write the number symbol for this fraction	Write the word name for this fraction
1. 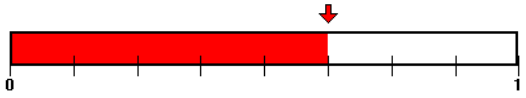				
2. 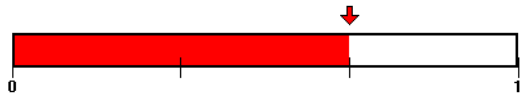				
3. 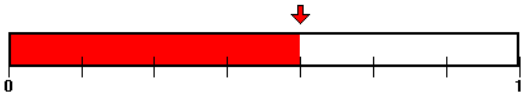				
4. 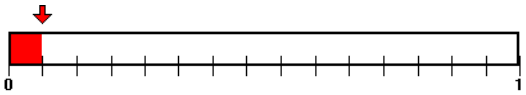				
5. 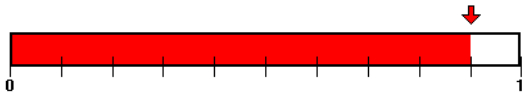				
6. 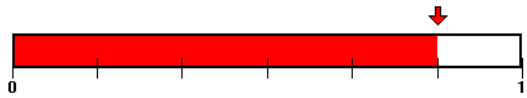				

3. Number Symbols with Circles

Name _____

FRACTION	Number of selected (red) parts	Number of parts in whole circle.	Write the number symbol for this fraction.	Write the word name for this fraction.
1. 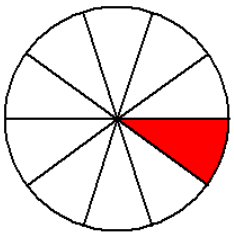				
2. 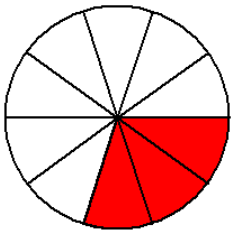				
3. 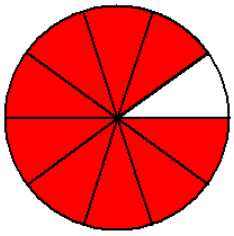				
4. 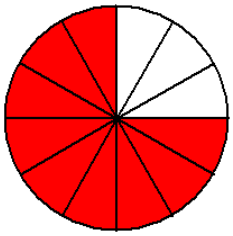				
5. 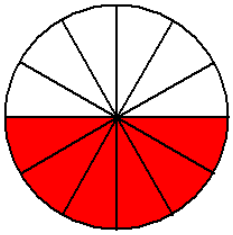				
6. 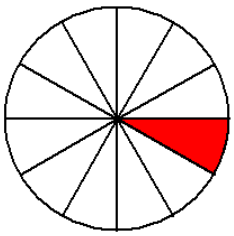				

4. Number Symbols with Lines

Name_____

FRACTION	Number of selected (red) parts	Number of parts in whole line	Write the number symbol for this fraction	Write the word name for this fraction
1. 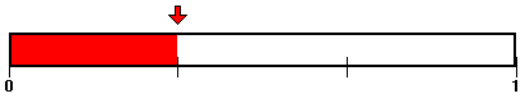				
2. 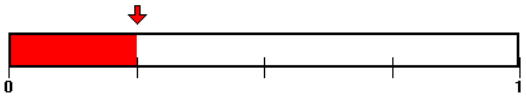				
3. 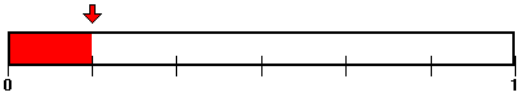				
4. 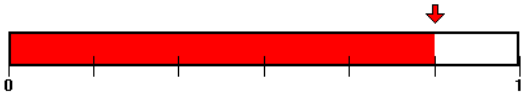				
5. 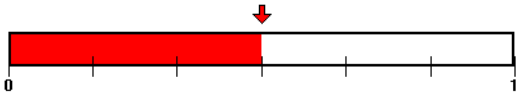				
6. 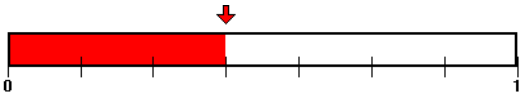				

5. Number Symbols with Circles and Lines

Name_____

FRACTION	Number of selected (red) parts	Number of parts in whole circle	Write the number symbol for this fraction	Write the word name for this fraction
1.				
2.				
3.				
4.				
5.				
6.				

6. Number Symbols 2 with Circles and Lines Name_____

FRACTION	Number of selected (red) parts	Number of parts in whole circle or line	Write the number symbol for this fraction.	Write the word name for this fraction.
1.				
2.				
3.				
4.				
5.				
6.				

7. Number Symbols with Circles and Lines

Name_____

FRACTION	Number of selected (red) parts	Number of parts in whole circle or line	Write the number symbol for this fraction	Write the word name for this fraction
1.				
2.				
3.				
4.				
5.				
6.				

8. Number Symbols with Circles and Lines

Name_____

FRACTION	Number of selected (red) parts	Number of parts in whole circle or line.	Write the number symbol for this fraction.	Write the word name for this fraction.
1.				
2.				
3.				
4.				
5.				
6.				