Mixed to Fraction Test

Name_____

Write the following in fraction form:

1.

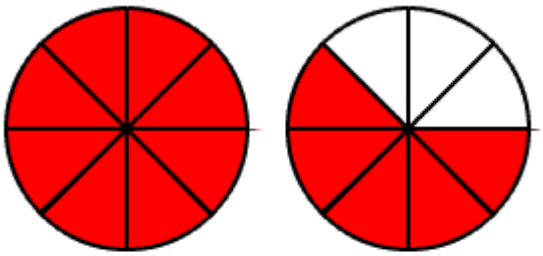

Mixed Form to Fraction Form.

$1\ \frac{5}{8} =$

2.

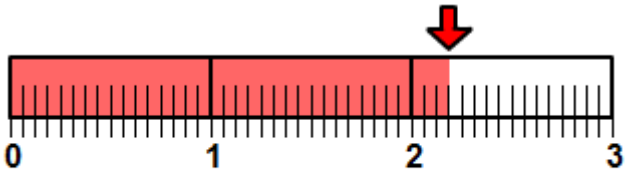

Mixed Form to Fraction Form.

$2\ \frac{3}{16} =$

3.

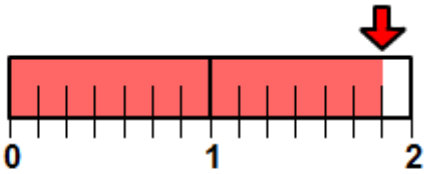

Mixed Form to Fraction Form.

$1\ \frac{6}{7} =$

4.

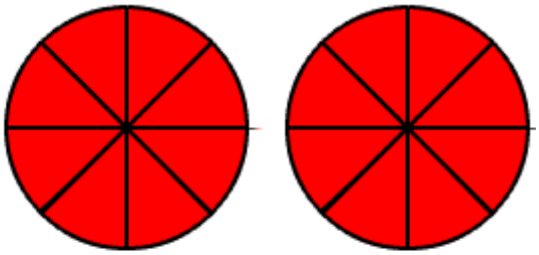

Whole Number Form to Fraction Form.

$2 \quad =$

Shade the fraction and complete the sentence by writing in fraction form.

5.

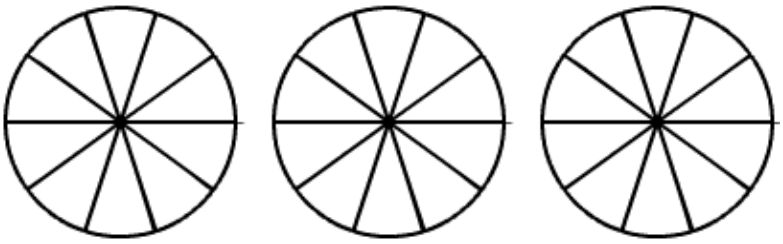

Mixed Form to Fraction Form.

$2\ \frac{3}{10} =$

6.

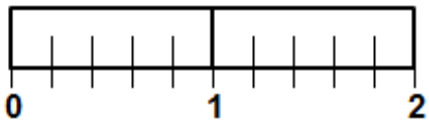

Mixed Form to Fraction Form.

$1\ \frac{3}{5} =$

7.

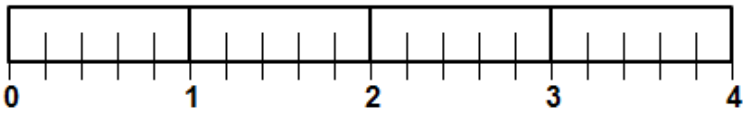

Mixed Form to Fraction Form.

$3\ \frac{1}{5} =$

8.

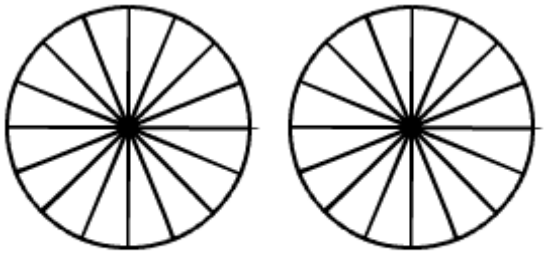

Mixed Form to Fraction Form.

$1\ \frac{9}{16} =$

Complete the sentences by writing in fraction form.

9.

$3\ \frac{3}{8} =$

.

10,

$2\ \frac{9}{10} =$