Identify Fractions Pretest

Name_____

FRACTION	Number of selected (red) parts	Number of parts in whole circle	Write the number symbol for this fraction	Write the word name for this fraction
1.				
2.				
3.				
4.				
5.				
6.				

Shade the following as indicated:

7.

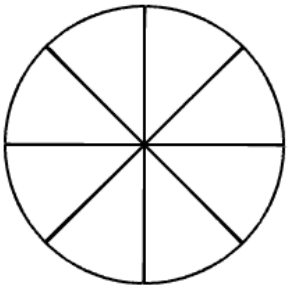

Shade 5/8of the circle

8

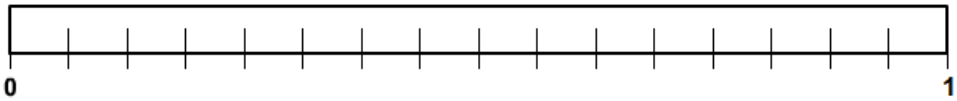

Shade 9/16 of the distance from 0 to 1.

9.

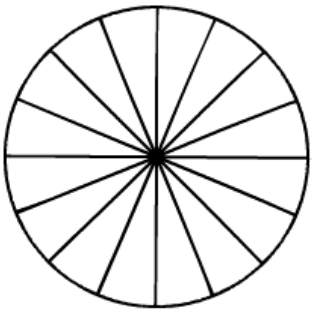

Shade 5/16of the circle

10 .

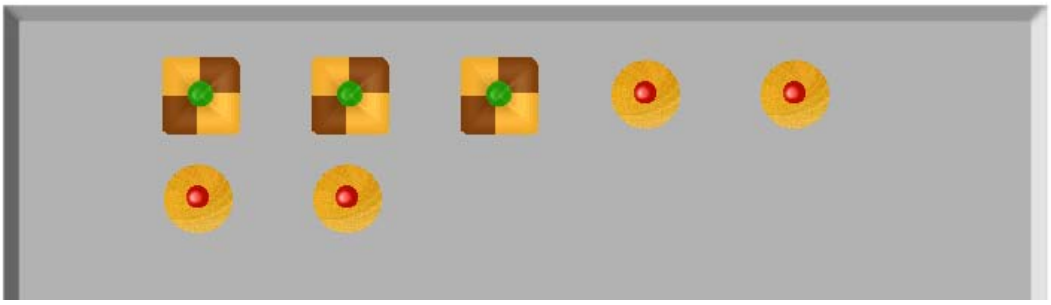

What fraction of the cookies are square?