Add Fractions Pretest

Name_____

Write a number sentence that describes each picture. The number sentence should show the addends and the sum..

1.

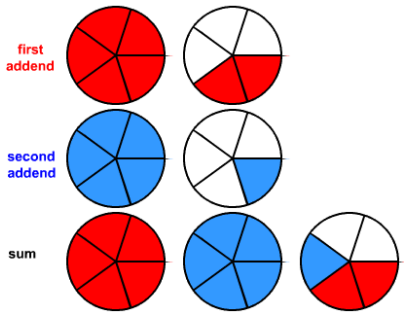

2.

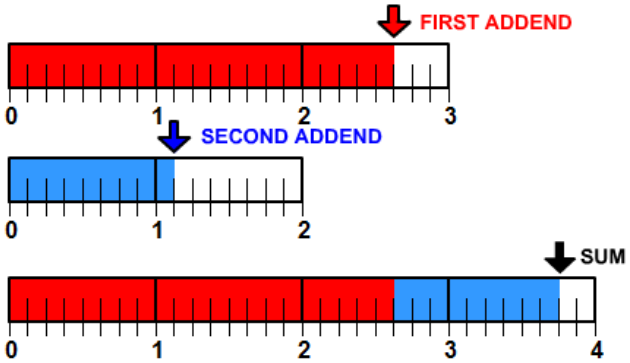

3.

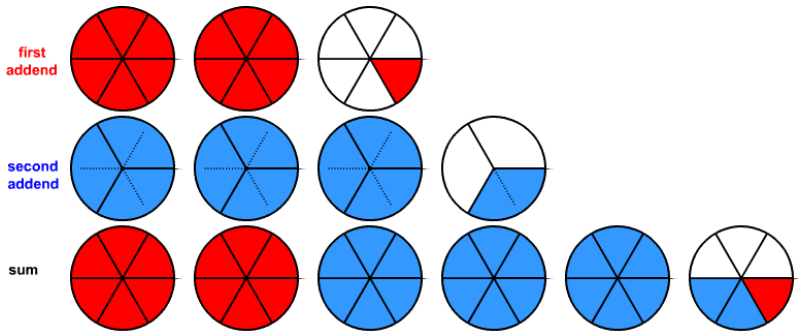

4.

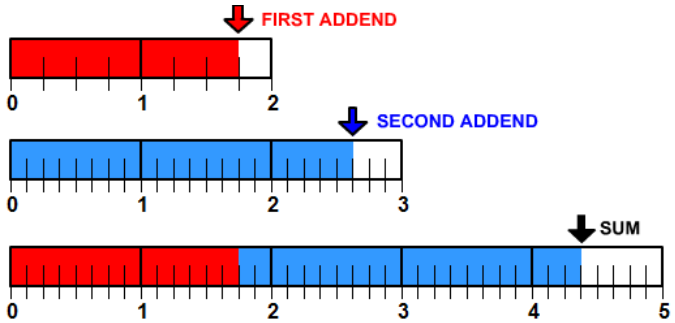

Shade the addends and the sum and complete the number sentence.

5.

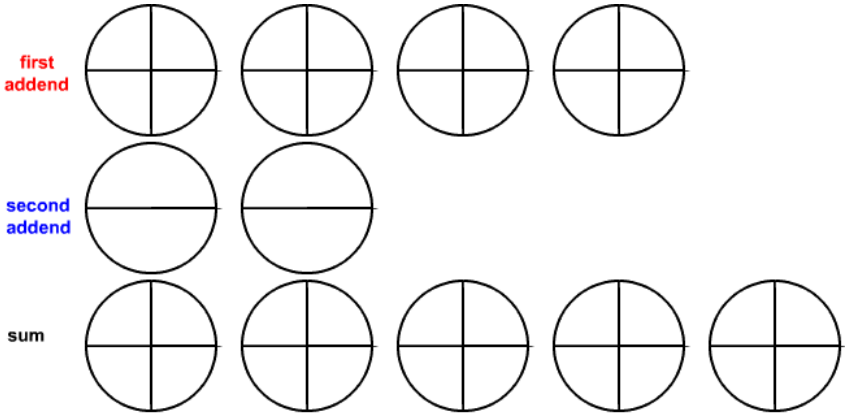

$3\frac{1}{4} + 1\frac{1}{2}$

6.

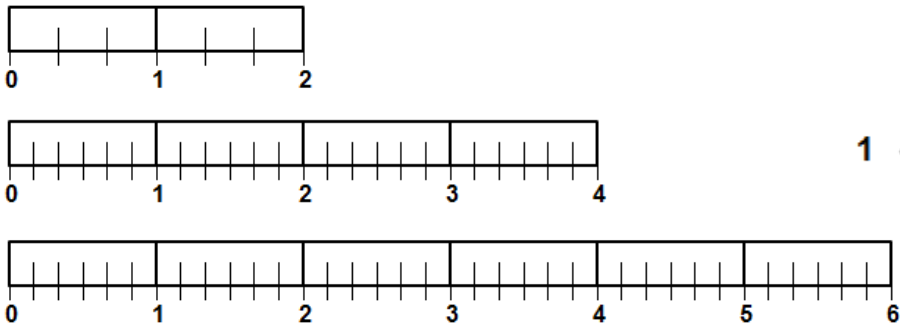

$1\frac{2}{3} + 3\frac{5}{6}$

7.

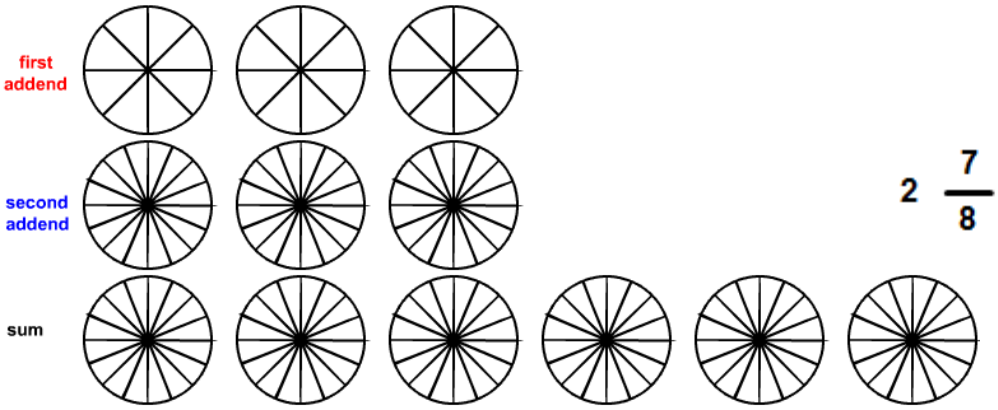

$2\frac{7}{8} + 2\frac{3}{16}$

8.

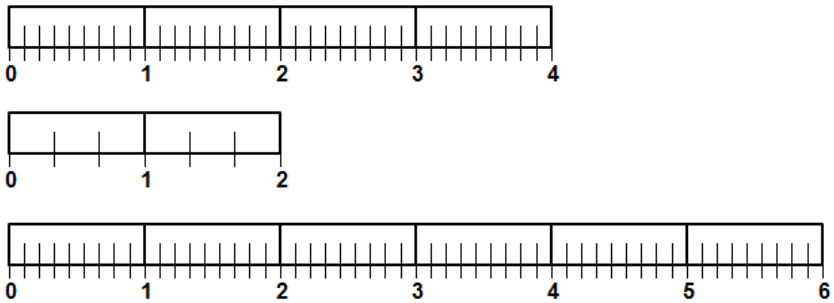

$3\frac{5}{9} + 1\frac{2}{3}$

Complete the number sentence by finding the sum for each.

9. $3\frac{7}{10} + 1\frac{4}{5}$

10. $2\frac{1}{5} + 3\frac{1}{3}$